HavaMATH

PHIẾU BÀI TẬP CUỐI TUẦN 19 – TOÁN 1

Bài 1. Số?

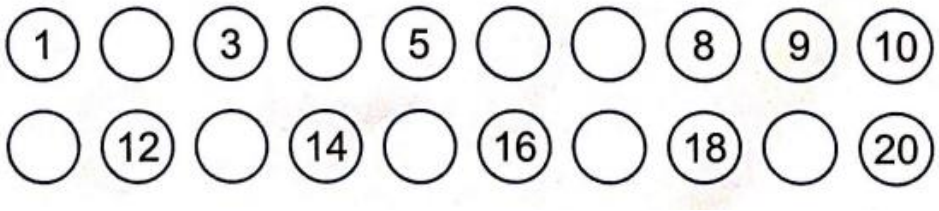

Bài 2. Tô màu vào số chỗ chấm tròn thích hợp (theo mẫu):

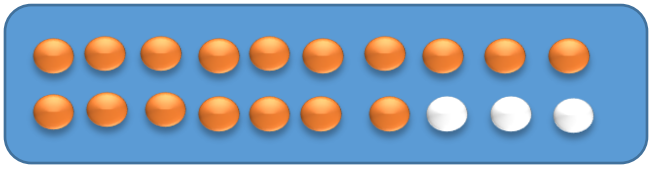

Mẫu:

17

a.

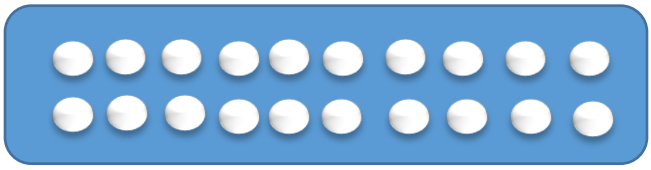

14

b.

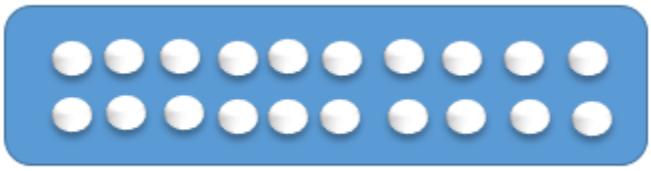

15

Bài 3. Số?

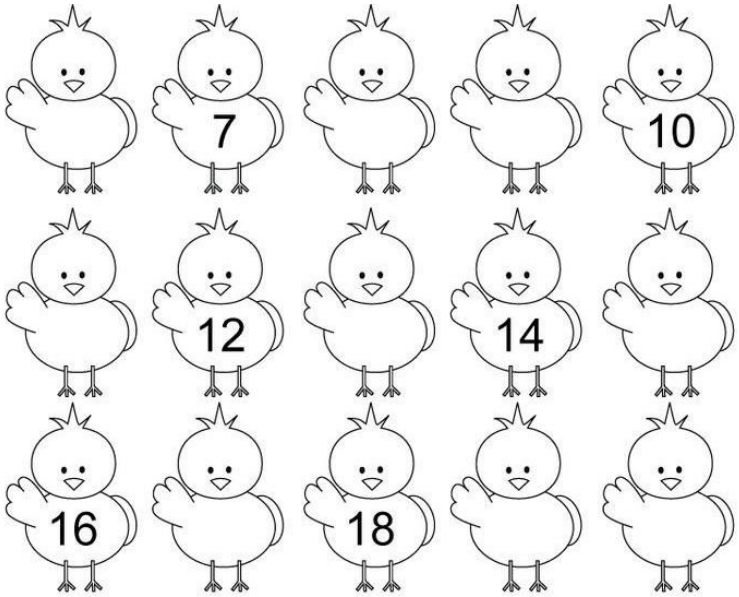

Bài 4. Nối

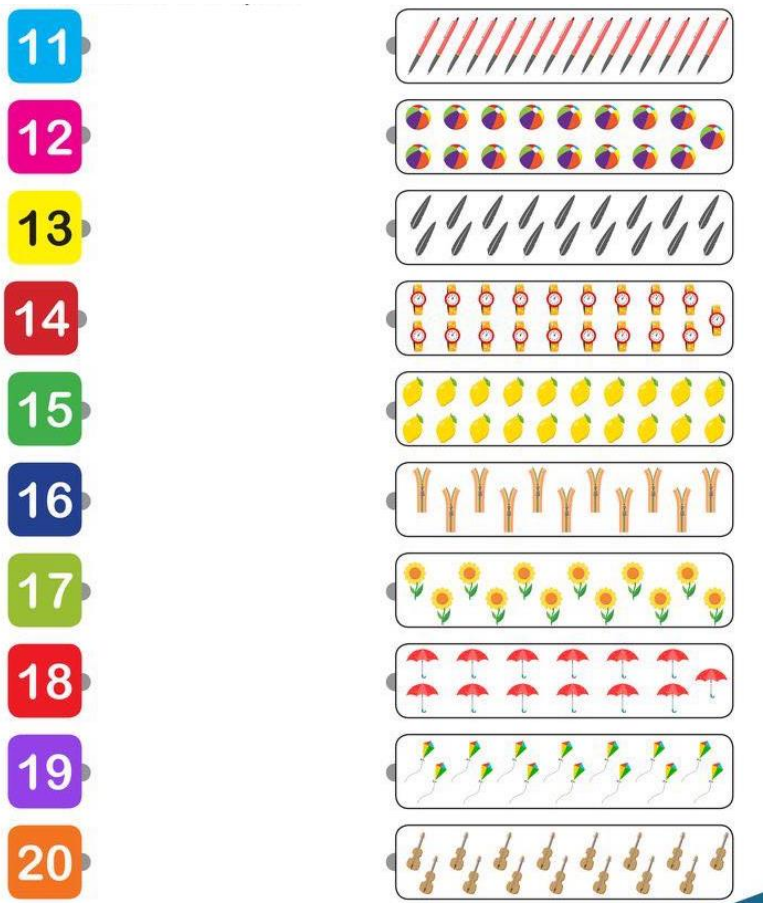

Bài 5: Số?

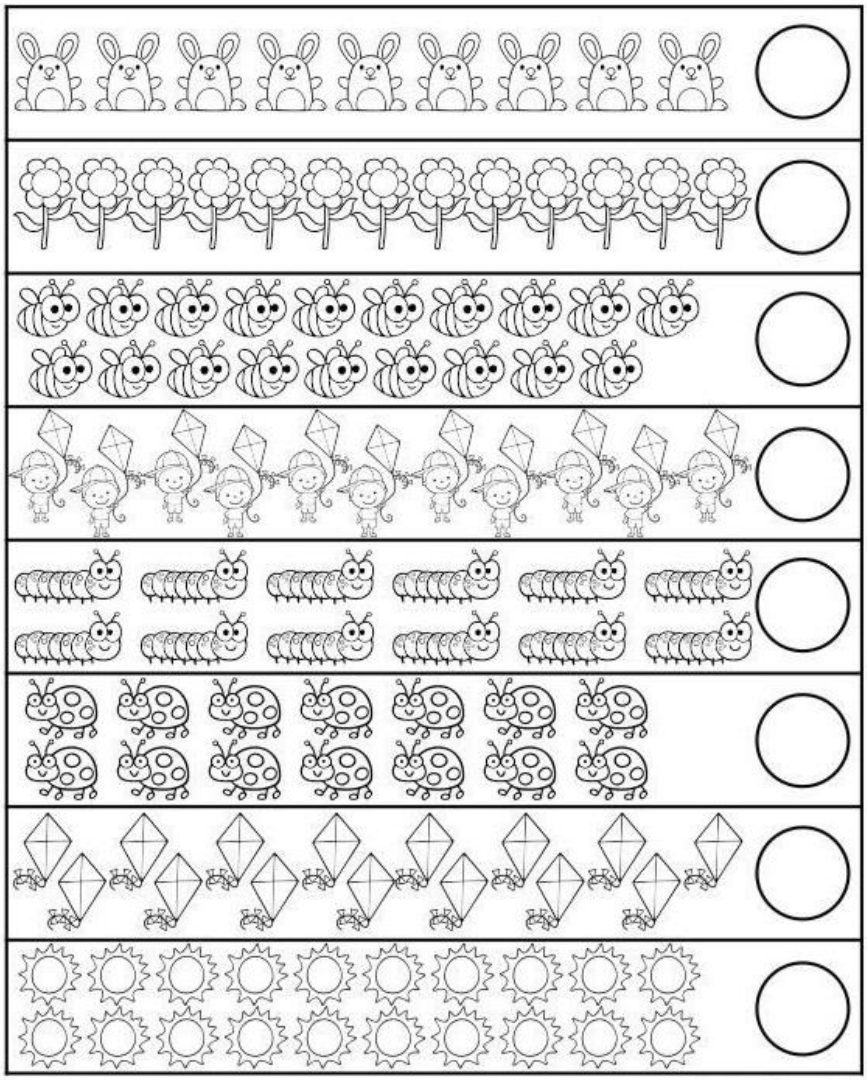